NAME _____

CONSTRUCTION 9 HAND TOOL KNOWLEDGE

1) Why is the end of a flexible tape rule movable?

_____

_____

2)

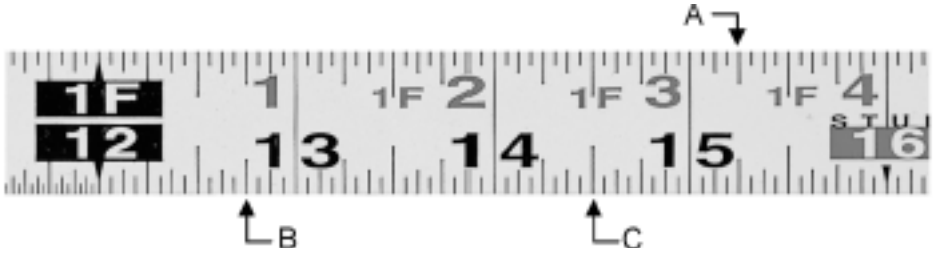

The Correct readings at the indicated marks on the imperial tape are:

A:_____

B:_____

3)

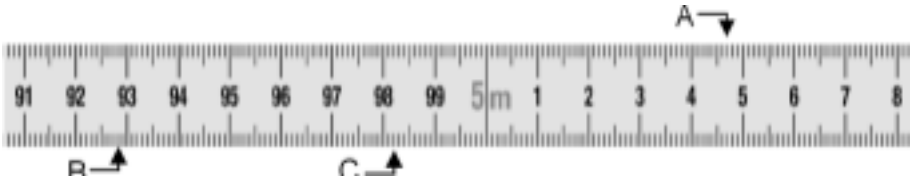

The Correct readings at the indicated marks on the imperial tape are:

A: _____

B: _____

4) What is a center punch used for? (more than just centering)

_____

_____

5) What device can be used to "copy the profile of an irregular surface"?

_____

6) To draw a line 90 degrees across a piece of material, a _____ is used.

7) A square with a small level inside is called a? _____

8)

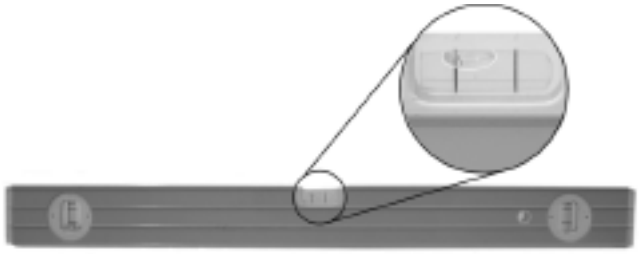

In figure 2, which end of the level must you raise to center the bubble and thus make the level, level? _____

9) A wood chisel is used to accurately carve out wood. What can be used to help tap the chisel into the material?

_____

10) A wood cutting saw with a stiff back is called? _____

11) A hand saw used to cut through metal is a? _____

12) Red aviation snips cut _____ while green cut _____.

13) Two jobs of files and rasps are to:_____

_____

14) To remove excess glue from wood, a. _____ can be used.

15) Which sandpaper would be more **fine**? 80 grit or. 400 grit

16) The size of a claw hammer is determined by the? _____

17) Describe the center of a nail set? _____

18) A flat end screw driver is known as a _____.

19) A square shaped end screw driver is known as a _____.

20) A "X" end screw driver is known as a _____.

21) To grip a small object, what kind of plier would you use? _____.

22) A wrench with 6 flat sides is known as a ?_____

23) What kind of clamp is in the shape of a "C"? _____

24) A clamp used to hold very wide material is a? _____